STD 6 - YEAR 2016
SOCIAL STUDIES/R.E

Time: 2Hrs 15 Mins

KARAM AREA

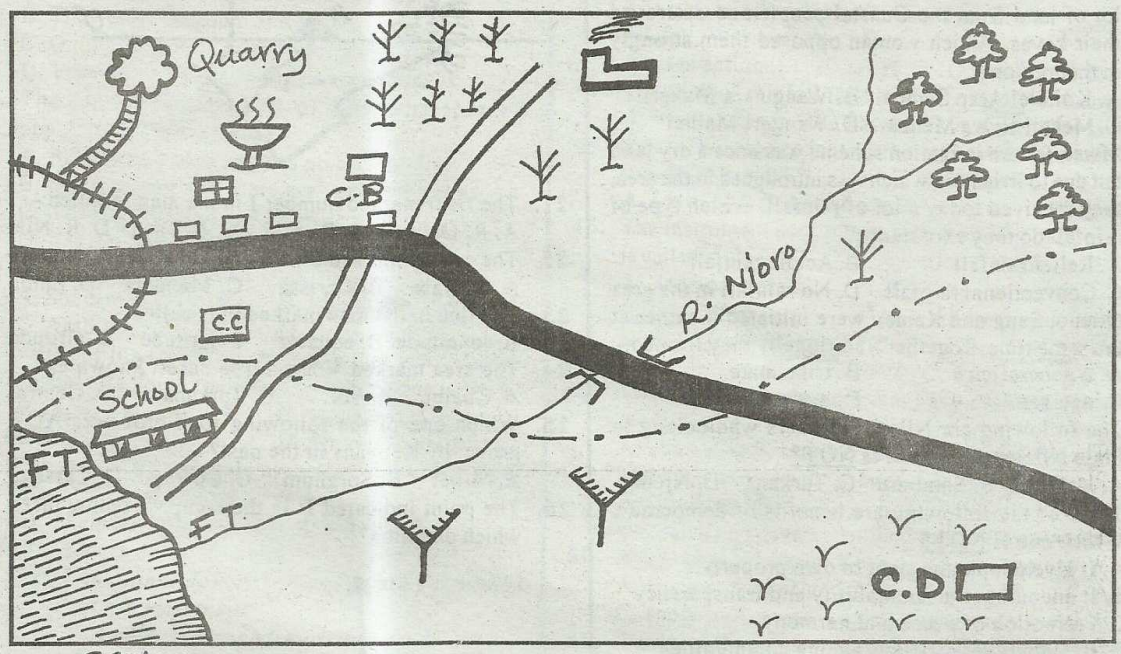

Scale: 0 1 2 3 4 5 6 7 8 9 10 11 12 13 14 Km.

KEY:-

	Shrine		*Tarmac road*		*Murram road*
	Railway line		*Divisional boundary*		*Banana*
	Forest		*Tea factory*	C.D	*Cattle dip*
C.B	*Cereal board*		*Health*		*Tea*
L.C	*Level crossing*		*Maize*	F.T	*Fish trap*

Use the map of Karam area to answer questions 1-7.

1. The general direction of the cattle dip from the quarry is:-
   A. North West B. South East C. North D. South
2. The following are types of food eaten in Karam area. Which one is NOT?
   A. Ugali B. Fish C. Bananas D. Beans
3. Among the following, which economic activity is NOT carried in the area?
   A. Transport and communication
   B. Fishing
   C. Mining
   D. Air transport
4. From the map, we can say the people of Karam area are:-
   A. Muslims B. Pagans
   C. Traditional believers D. Christians
5. Karam area has _____ as a senior provincial administrator.
   A. chief
   B. assistant chiefs
   C. district officer
   D. district commissioner
6. The type of climate found to the North East on the Karam area is likely to be:-
   A. wet and hot B. hot and dry
   C. hot and cold D. cool and wet

Test compiled by Schools Net Kenya, Term 1, 2016 | Available online at www.schoolsnetkenya.com
Contact details: E-mail: infosnkenya@gmail.com | Mobile: 0711882227

7. The land in Karam area rises from ____ to _____
A. North West to South East
B. South West to North East
C. North East to South West
D. North West to South

8. The neighbours of Kenya includes the following **EXCEPT:-**
A. Sudan B. Uganda C. Rwanda D. Ethiopia

9. The following are Bantu speakers found in Kenya
A. Abakuria and Taita B. Pokomo and Luo
C. Abagusii and Nandi D. Rendille and Abasuba

10. Between 1895 and 1913 the European had taken a lot of land from the Coastal people and destroyed their kayas. Which woman opposed them strongly in that region?
A. Koitalel Arap Samoei B. Wangu wa Makeri
C. Mekatilili wa Menza D. Wangari Mathai

11. Mwea Tebere irrigation scheme was once a dry land but due to irrigation which was introduced in the area, they received today a lot of rainfall. Which type of rainfall do they experience?
A. Relief rainfall B. Acidic rainfall
C. Convectional rainfall D. No rainfall in the area

12. Otieno, Sang and Kamau were initiated together at the same time. Together traditionally they formed:-
A. a generation B. tribe mate
C. age set D. age group

13. The following are Nilotic speakers who belong to Plain Nilotes which one is **NOT?**
A. Kalenjin B. Samburu C. Turkana D. Njemps

14. Three of the following are benefits of democracy. Which one is **NOT?**
A. It give people the right to own property
B. It encourages accountability and transparency
C. Promotion of peace and harmony
D. It encourages conflicts among communities

15. Which language group came to Kenya **MAINLY** because of trade?
A. Nilotes B. The Semites
C. The Cushites D. The Bantu

16. The areas around Mount Marsabit has a higher population than the surrounding area mainly because:-
A. there is a greater security
B. it is the administrative headquarters
C. there are more social facilities
D. the area is wetter

17.

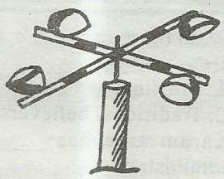

The diagram shows a weather instrument. What is its name and function?

A. Windsock - strength of wind
B. Anemometer - speed of wind
C. Windvane - speed of wind
D. Barometer - atmospheric pressure

18. Which of the following things **CANNOT** have its symbol on the key of a map?
A. A margin B. A mountain peak
C. A river D. A road

19. Who is the majority leader in the 11th Parliament?
A. Justine Muturi B. Aden Duale
C. Isaac Hassan D. Jakoyo Midiwo

20. The Turkana call their God _____
A. Enkai B. Cheptalel C. Akuj D. Asis

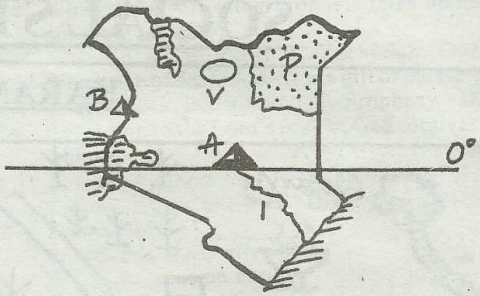

Use the map of Kenya to answer questions 21-24.

21. The river marked number **I** in the map is called:-
A. R. Galana B. R. Athi C. R. Tana D. R. Nile

22. The county marked **P** is called:-
A. Moyale B. Garissa C. Mandera D. Embu

23. The line in the map marked 0° is called:-
A. longitude B. equator C. latitude D. altitude

24. The area marked **V** has a true desert known as:-
A. Chalbi B. Voi C. Turkana D. Central

25. Which one of the following food crop was **NOT** grown by Kenyans in the past?
A. Millet B. Sorghum C. Coffee D. Cassava

26.

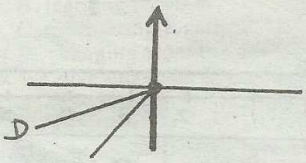

The point indicated **D** in the compass below faces which direction?

A. North South West B. West South West
C. South South West D. West West South

27. The following are physical features of the same category. Which one is odd one out?
A. Lake B. Hills C. Valleys D. Mountains

28. River Ewaso Nyiro North drains its water into the:-
A. Saiwa swamp B. Lorian swamp
C. Indian Ocean D. Yala swamp

29. Another name for black cotton soil is _____
A. clay soil B. volcanic soil
C. loamy soil D. young soil

30. Which of the following activities can be done on volcanic soils?
A. Mining sand B. Growing mangoes
C. Growing sugarcane D. Growing tea

31. According to the new constitution, which name is given to the vice president?
A. President B. Governor
C. Deputy president D. Deputy governor

32. The cutting down of trees without replacing them is called:-
A. re-afforestation B. afforestation
C. deforestation D. agro-forestry

Test compiled by Schools Net Kenya, Term 1, 2016 | Available online at www.schoolsnetkenya.com
Contact details: E-mail: infosnkenya@gmail.com | Mobile: 0711882227

33. The type of vegetation that is likely to be found along the coastal lowlands and have features like breathing roots is **LIKELY** to be:
A. coconuts B. mangrove
C. savannah D. heath and moorland

34. The type of vegetation found along Lorian swamp is:-
A. forest vegetation B. mangrove
C. swamp vegetation D. savannah

35. Which of the following statement is **NOT** true about the River-Lake-Nilotes of Kenya?
A. They originated from Southern Sudan
B. They grew sorghum and millet
C. Only Luo belong to this group of Kenya
D. They live only along the rivers and lakes

36. The North Eastern part of Kenya is sparsely populated mainly because:-
A. it has poor roads and has no railway line
B. it is very hot and there are very few towns
C. it has low rainfall and infertile soils
D. it is dry and insecure

37. The Semites originated from _____
A. Southern Ethiopia B. Southern Sudan
C. Arabia D. Congo forest

38. Three of the following are ways that were used to educate the youth traditionally. Which one is **NOT?**
A. Imitation B. Stories
C. Reading D. Apprenticeship

39. The following are some aspects of culture of some communities in Kenya:
(i) Female circumcision is practised
(ii) Elders settle disputes
(iii) Traditional dances and songs are performed for entertainment
(iv) Forced or arranged marriages are encouraged
(v) The needy and children are taken care of
Which one of the following combinations consists of aspects of culture that should be preserved?
A. (i), (ii), (iii) B. (ii), (iii), (iv)
C. (i), (iii), (v) D. (iii), (iv), (v)

40. I was a leader of a community in Eastern province. When the Europeans came, I gave them a place to built a fort. I was a major trader with the people at the Coast. Who am I?
A. Waiyaki B. Masaku
C. Kenyatta D. Nabongo

41. The Nandi Orkoiyot who prophesied that a snake would pass through Nandi land was:-
A. Orkoiyot Koitalel Arap Samoei
B. Kimnyole Arap Turkat
C. Arap Samoei Saina
D. Orkoiyot Kimnyole

42. The table below shows various minerals mined in Eastern Africa and their uses. Which mineral is **WRONGLY** matched?

	Mineral	Its use
A.	Copper	Making coins
B.	Diamond	Making filter
C.	Fluorspar	Manufacture of toothpaste
D.	Limestone	Manufacture of cement

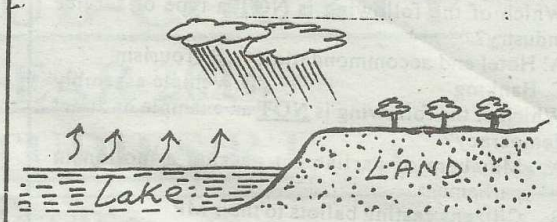

Use the diagram to answer questions 43-44.

43. The type of rainfall shown above is called _____ rainfall.
A. convectional B. relief C. dry D. short

44. The kind of rainfall falls in the _____ of Kenya.
A. highlands B. lake basin C. valleys D. plains

45. The following are factors that affect climate which one **DOES NOT?**
A. Latitude B. Longitude C. Altitude D. Wind

46. The instrument used to measure the strength of wind is called:-
A. anemometer B. windvane
C. windmeter D. windsock

47. Elections in Kenya are held after every _____ years.
A. 10 B. 8 C. 6 D. 5

48. The hills in the plateaus that have resisted erosion are called:-
A. volcanoes B. inselbergs C. sand-dunes D. ranges

49. The head of a county is known as:-
A. Divisional Officer B. Governor
C. District Officer D. District Commissioner

50. At the peak of mount Kenya you can find _____
A. heath and moorland B. fog
C. snow D. minerals

51. Which of the following methods is commonly used for fishing in oceans?
A. Gill net B. Basket trap
C. Hook and line D. Purse seining

52. Which one of the following groups of fish is caught in inland fisheries?
A. Tilapia, mudfish, trout
B. Lobster, dagaa, oysters
C. Nile perch, tuna, mullet
D. Parrot fish, kingfish, crab

53. The following are characteristics of forests in Kenya:
(i) They have many different type of trees
(ii) They have thick undergrowth
(iii) They mainly have softwood trees
(iv) Trees of the same type grow in rows
Which combination of characteristics of forests applies to a natural forest only?
A. (i), (ii), (iii) B. (i), (ii), (iv)
C. (ii), (iii), (iv) D. (iii), (iv), (v)

54. Which one of the following trees is a softwood?
A. Oak B. Elgon teak C. Camphor D. Cypress

55. The **MAIN** problem facing wildlife in Kenya is:-
A. drought
B. human activities in wildlife areas
C. flooding during rainy season
D. overgrazing

56. How many counties are there in Kenya?
A. 47 B. 290 C. 8 D. 12

Test compiled by Schools Net Kenya, Term 1, 2016 | Available online at www.schoolsnetkenya.com
Contact details: E-mail: infosnkenya@gmail.com | Mobile: 0711882227

57. Which of the following is **NOT** a type of service industry?
A. Hotel and accommondation B. Tourism
C. Banking D. Vehicle assembly

58. Which of the following is **NOT** an example of direct democracy?
A. Members of parliament passing a motion in parliament
B. Citizens casting ballots to their MP
C. Villagers deciding where a cattle dip will be built
D. Prefects attending a school committee meeting

59. A situation where the laws of a country are **NOT** respected is a state of:-
A. peacefulness B. lawlessness
C. resolution D. reinforcement

60. Three of the following show that the rule of law is followed. Which one **DOES NOT?**
A. People respect one another
B. Children go to school safely
C. Wrongdoers are arrested and punished
D. Criminals raid banks every fortnight

C.R.E

61. Which of the following is **NOT** an effect of irresponsible behaviour?
A. Early pregnancy
B. School dropouts
C. Contracting sexually transmitted diseases
D. Happiness

62. The following commandments explains our duty to God. Which one **DOES NOT?**
A. Do not commit adultery
B. Worship no other God but me
C. Do not use my name in vain
D. Observe the Sabbath day and keep it holy

63. During the early days of king David, his work was:-
A. to fight in battles B. to make tents
C. to take care of sheep D. to kill lions

64. Which of the following qualities would the Holy Spirit of God not give?
A. Kindness B. Honesty C. Love D. Jealousy

65. Which one of the following is a symbol of new life in Christ?
A. Birth B. Resurrection C. Baptism D. Communion

66. Pentecostal day was first celebrated in:-
A. Galilee B. Bethlehem C. Egypt D. Jerusalem

67. Jesus taught his followers that they should pray:-
A. all day long B. with humility
C. while in a hurry D. very loudly and clearly

68. Who among the following asked God for wisdom?
A. Solomon B. Elijah C. Adam D. Peter

69. The apostle creed was taught by the _____ to the early Christians.
A. men B. apostles C. priest D. pastors

70. Jesus ascended into heaven at a place called:-
A. Jerusalem B. Galilee C. Bethany D. Antioch

71. Who was given the name Israel by God?
A. Joseph B. Jacob C. Moses D. Abraham

72. In the Apostles creed the communion of saints means:-
A. believing internal life to come
B. believing in the resurrection of the body
C. Christians who believe in Jesus today
D. Christians both alive and dead who believe in Jesus

73. The most important lesson Christians learn from the life of king David is to:-
A. be humble before God
B. forgive one's enemies
C. seek forgiveness from God
D. be faithful to their friends

74. Who of the following prophets talks about a new covenant of love?
A. Jeremiah B. Amos C. Zachariah D. Malachi

75. Which one of the following is a gift of the Holy Spirit?
A. Kindness B. Patience C. Prophecy D. Peace

76. According to the Lord's prayer, God forgives us only when we _____
A. forgive others B. love them
C. pray for our enemies D. forgive ourselves

77. Eternal life is _____
A. life that starts after death
B. life of Jesus on earth
C. life that never ends
D. life that starts when one believes in Jesus

78. Jesus said to his mother, "there is your son" **John 19:26**. Who was Jesus referring to?
A. Peter B. Andrew C. James D. John

79. Which prophet helped seal the covenant between the Israelites and God?
A. Moses B. Jeremiah C. Elijah D. Isaiah

80. The covenant between the people of Israel and God took place at:-
A. Mt. Sinai B. Jericho C. Jerusalem D. Nazareth

81. God promised a new covenant through:-
A. Moses B. Elijah C. Jeremiah D. Elisha

82. New life is:-
A. receiving new items
B. learning together
C. celebrating together
D. changing from the old ways to new ones

83. We give our lives to God when we _____
A. pray always B. serve them
C. call them D. work always

84. The resurrection of Jesus teaches Christians that they should:-
A. be sad when their friends die
B. believe in eternal life
C. wait for Jesus to come
D. go to look for the dead

85. A Christian starts a new life when he/she _____
A. goes to church on Sunday
B. call the name of God
C. is mature adult
D. believe in God and be baptized

86. By healing a paralytic man, Jesus shows that He has power to _____
A. provide B. care C. forgive sins D. sympathize

87. Simon, Andrew, John and James were the first disciples to be called by Jesus. They all worked as:-
A. fishermen B. farmers
C. carpenters D. tent makers

88. David's greatest friend was:-
A. Jonathan B. Saul C. Peter D. John

89. The following would lead to a happy relationship **EXCEPT:-**
A. respect B. love C. partiality D. peace

90. Which of the following was a traditional way of showing peace?
A. Facing each other B. Shaking hands
C. Not respecting each other D. Staying apart

Test compiled by Schools Net Kenya, Term 1, 2016 | Available online at www.schoolsnetkenya.com
Contact details: E-mail: infosnkenya@gmail.com | Mobile: 0711882227